Wood Lathe Homework Name:

1)

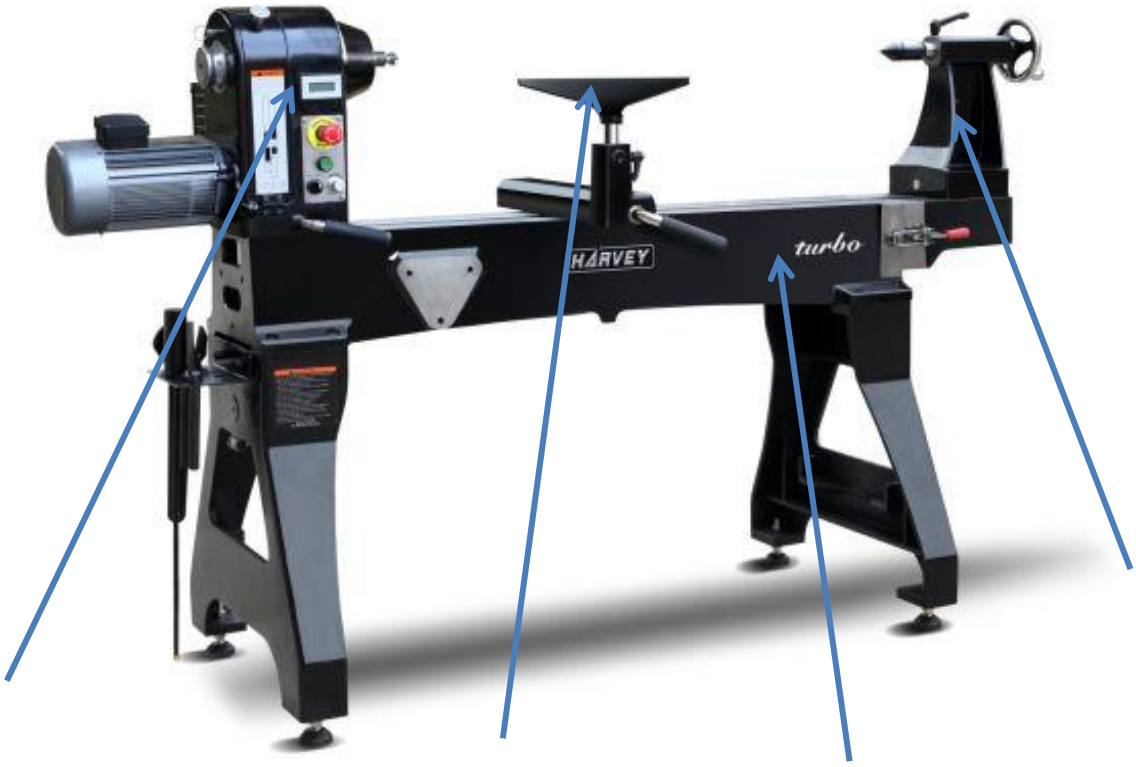

Name the parts of the wood lathe correctly:

2) Name the following lathe tools and what they are for:

Image	Name	Use
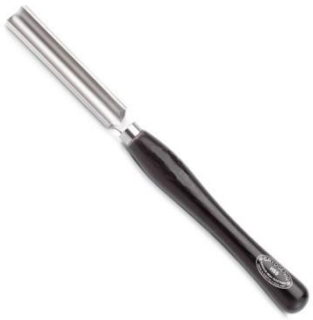		
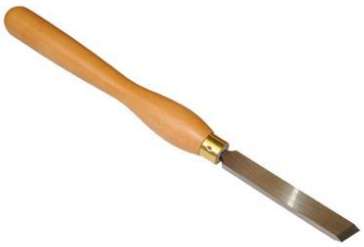		

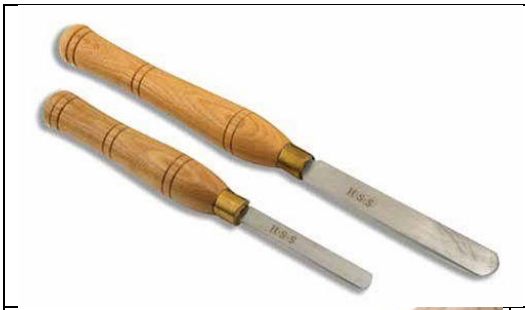		
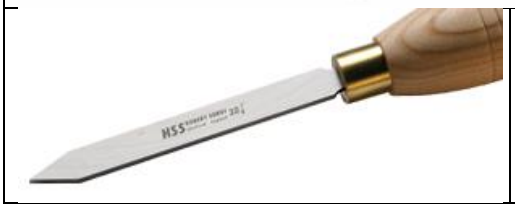		

3) List the five stages involved in preparing a wood-blank for turning:

Stage 1
Stage 2
Stage 3
Stage 4
Stage 5